Module 5: Theories of Failure

Objectives:

The objectives/outcomes of this lecture on "Theories of Failure" is to enable students for

1. Recognize loading on Structural Members/Machine elements and allowable stresses.
2. Comprehend the Concept of yielding and fracture.
3. Comprehend Different theories of failure.
4. Draw yield surfaces for failure theories.
5. Apply concept of failure theories for simple designs

1. Introduction:

Failure indicate either fracture or permanent deformation beyond the operational range due to yielding of a member. In the process of designing a machine element or a structural member, precautions has to be taken to avoid failure under service conditions.

When a member of a structure or a machine element is subjected to a system of complex stress system, prediction of mode of failure is necessary to involve in appropriate design methodology. Theories of failure or also known as failure criteria are developed to aid design.

1.1 Stress-Strain relationships:

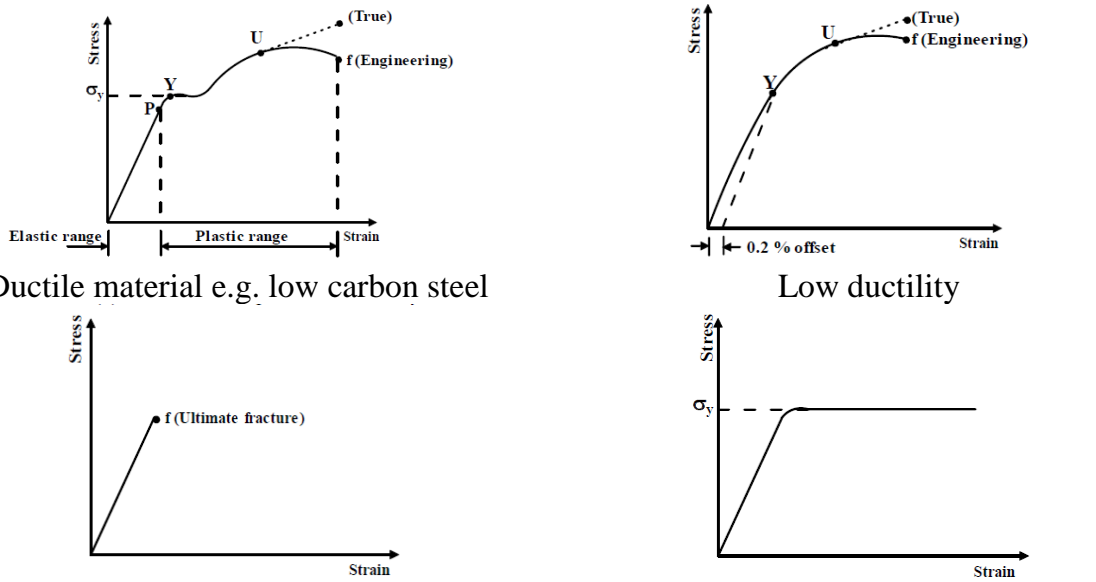

Figure-1: Stress-Strain Relationship

Following Figure-1 represents stress-strain relationship for different type of materials.

Bars of ductile materials subjected to tension show a linear range within which the materials exhibit elastic behaviour whereas for brittle materials yield zone cannot be identified. In general, various materials under similar test conditions reveal different behaviour. The cause of failure of a ductile material need not be same as that of the brittle material.

1.2 Types of Failure:

The two types of failure are,

Yielding - This is due to excessive inelastic deformation rendering the structural member or machine part unsuitable to perform its function. This mostly occurs in ductile materials.

Fracture - In this case, the member or component tears apart in two or more parts. This mostly occurs in brittle materials.

1.3 Transformation of plane stress:

For an element subjected to biaxial state of stress the normal stress on an inclined plane is determined as,

$$\sigma_{x^1} = \frac{\sigma_x+\sigma_y}{2} + \frac{\sigma_x-\sigma_y}{2} Cos\ 2\theta + \tau_{xy} Sin\ 2\theta \qquad \text{- Eq-1}$$

Similarly, on the same inclined plane the value of the shear stress is determined as,

$$\tau_{x^1y^1} = \frac{\sigma_x-\sigma_y}{2} Sin\ 2\theta + \tau_{xy} Cos\ 2\theta \qquad \text{- Eq-2}$$

The above equations (Eq-1 and Eq-2) are used to determine the condition when the normal stress and shear stress values are maximum/minimum by differentiating them with respect to θ and equating to zero. The substitution of the results in these equations determines maximum and minimum normal stress known as principal stresses and maximum shear stress as indicated by the following expressions (Eq-3 and Eq-4).

$$\sigma_{max,min} = \frac{\sigma_x+\sigma_y}{2} \pm \sqrt{\left(\frac{\sigma_x+\sigma_y}{2}\right)^2 + \tau_{xy}^2} \qquad \text{- Eq.-3}$$

$$\tau_{max} = \sqrt{\left(\frac{\sigma_x-\sigma_y}{2}\right)^2 + \tau_{xy}^2} \qquad \text{- Eq-4}$$

1.4 Use of factor of safety in design:

In designing a member to carry a given load without failure, usually a factor of safety (FS or N) is used. The purpose is to design the member in such a way that it can carry N times the actual working load without failure. Factor of safety is defined as Factor of Safety (FS) = Ultimate Stress/Allowable Stress.

2. Theories of Failure:

a) Maximum Principal Stress Theory (Rankine Theory)
b) Maximum Principal Strain Theory (St. Venant's theory)
c) Maximum Shear Stress Theory (Tresca theory)
d) Maximum Strain Energy Theory (Beltrami's theory)

2.1 Maximum Principal Stress Theory (Rankine theory)

According to this, if one of the principal stresses σ_1 (maximum principal stress), σ_2 (minimum principal stress) or σ_3 exceeds the yield stress (σ_y), yielding would

occur. In a two dimensional loading situation for a ductile material where tensile and compressive yield stress are nearly of same magnitude

$\sigma_1 = \pm \sigma_y$ $\sigma_2 = \pm\sigma_y$

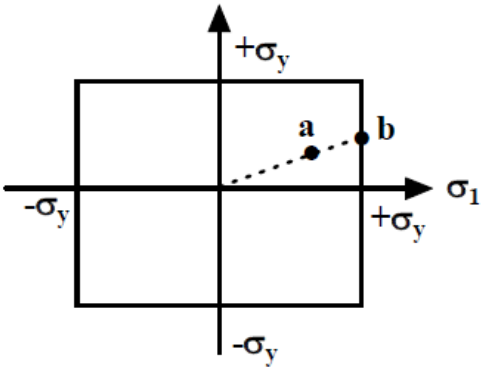

Figure- 2: Yield surface corresponding to maximum principal stress theory

Yield surface for the situation is, as shown in Figure-2

Yielding occurs when the state of stress is at the boundary of the rectangle. Consider, for example, the state of stress of a thin walled pressure vessel. Here $\sigma_1 = 2\sigma_2$, σ_1 being the circumferential or hoop stress and σ_2 the axial stress. As the pressure in the vessel increases, the stress follows the dotted line. At a point (say) a, the stresses are still within the elastic limit but at b, σ_1 reaches σ_y although σ_2 is still less than σ_y. Yielding will then begin at point b. This theory of yielding has very poor agreement with experiment. However, this theory is being used successfully for brittle materials.

2.2 Maximum Principal Strain Theory (St. Venant's Theory)

According to this theory, yielding will occur when the maximum principal strain just exceeds the strain at the tensile yield point in either simple tension or compression. If ε_1 and ε_2 are maximum and minimum principal strains corresponding to σ_1 and σ_2, in the limiting case

$\varepsilon_1 = (1/E)(\sigma_1 - \nu\sigma_2)$ $|\sigma_1| \geq |\sigma_2|$

$\varepsilon_2 = (1/E)(\sigma_2 - \nu\sigma_1)$ $\quad |\sigma_2| \geq |\sigma_1|$

This results in,

$E\,\varepsilon_1 = \sigma_1 - \nu\sigma_2 = \pm\sigma_0$
$E\,\varepsilon_2 = \sigma_2 - \nu\sigma_1 = \pm\sigma_0$

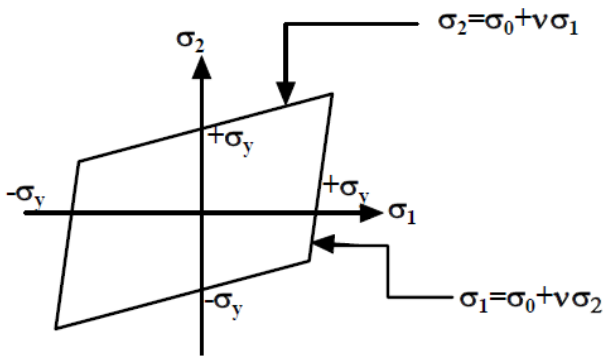

Figure-3: Yield surface corresponding to maximum principal strain theory

The boundary of a yield surface in this case is shown in Figure – 3.

2.3 Maximum Shear Stress Theory (Tresca theory)

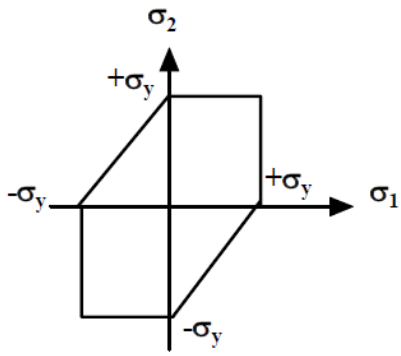

Figure – 4: Yield surface corresponding to maximum shear stress theory

According to this theory, yielding would occur when the maximum shear stress just exceeds the shear stress at the tensile yield point. At the tensile yield point $\sigma_2 = \sigma_3 = 0$ and thus maximum shear stress is $\sigma_y/2$. This gives us six conditions for a three-dimensional stress situation:

$\sigma_1 - \sigma_2 = \pm\sigma_y$
$\sigma_2 - \sigma_3 = \pm\sigma_y$
$\sigma_3 - \sigma_1 = \pm\sigma_y$

In a biaxial stress situation (Figure - 4) case, $\sigma_3 = 0$ and this gives

$\sigma_1 - \sigma_2 = \sigma_y$	if $\sigma_1 > 0, \sigma_2 < 0$
$\sigma_1 - \sigma_2 = -\sigma_y$	if $\sigma_1 < 0, \sigma_2 > 0$
$\sigma_2 = \sigma_y$	if $\sigma_2 > \sigma_1 > 0$
$\sigma_1 = -\sigma_y$	if $\sigma_1 < \sigma_2 < 0$
$\sigma_1 = -\sigma_y$	if $\sigma_1 > \sigma_2 > 0$
$\sigma_2 = -\sigma_y$	if $\sigma_2 < \sigma_1 < 0$

This criterion agrees well with experiment.

In the case of pure shear, $\sigma_1 = -\sigma_2 = k$ (say), $\sigma_3 = 0$
and this gives $\sigma_1 - \sigma_2 = 2k = \sigma_y$

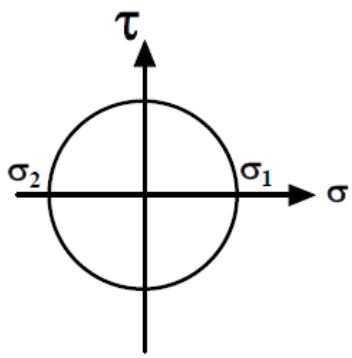

Figure – 5: Mohr's circle for

This indicates that yield stress in pure shear is half the tensile yield stress and this is also seen in the Mohr's circle (Figure - 5) for pure shear.

pure shear

2.4 Maximum strain energy theory (Beltrami's theory)

According to this theory failure would occur when the total strain energy absorbed at a point per unit volume exceeds the strain energy absorbed per unit volume at the tensile yield point. This may be expressed as,

$$(1/2)(\sigma_1\ \varepsilon_1 + \sigma_2\ \varepsilon_2 + \sigma_3\ \varepsilon_3) = (1/2)\ \sigma_y\ \varepsilon_y$$

Substituting ε_1, ε_2, ε_3 and ε_y in terms of the stresses we have

$$\sigma_1^2 + \sigma_2^2 + \sigma_3^2 - 2\,\upsilon\,(\sigma_1\ \sigma_2 + \sigma_2\ \sigma_3 + \sigma_3\sigma_1) = \sigma_y^2$$
$$(\sigma_1/\ \sigma_y)^2 + (\sigma_2/\ \sigma_y)^2 - 2\nu(\sigma_1\ \sigma_2/\ \sigma_y^2) = 1$$

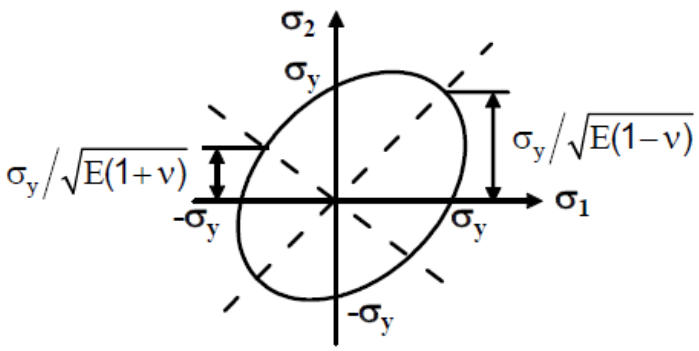

Figure – 6: Yield surface corresponding to Maximum strain energy theory.

The above equation represents an ellipse and the yield surface is shown in Figure - 6

It has been shown earlier that only distortion energy can cause yielding but in the above expression at sufficiently high hydrostatic pressure $\sigma_1 = \sigma_2 = \sigma_3 = \sigma$ (say), yielding may also occur. From the above we may write $\sigma^2(3 - 2\nu) = \sigma_y^2$ and if $\nu \sim 0.3$, at stress level lower than yield stress, yielding would occur. This is in contrast to the experimental as well as analytical conclusion and the theory is not appropriate.

2.5 Superposition of yield surfaces of different failure theories:

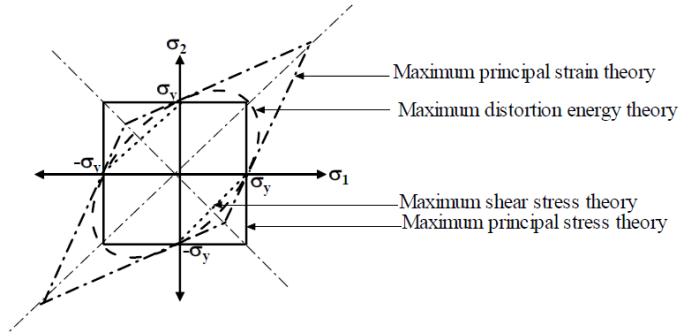

Figure – 7: Comparison of different failure theories

A comparison among the different failure theories can be made by superposing the yield surfaces as shown in figure – 7. It is clear that an immediate assessment of failure probability can be made just by plotting any experimental in the combined yield surface. Failure of ductile materials is most accurately governed by the distortion energy theory where as the maximum principal strain theory is used for brittle materials.

Numerical-1: A shaft is loaded by a torque of 5 KN-m. The material has a yield point of 350 MPa. Find the required diameter using Maximum shear stress theory. Take a factor of safety of 2.5.

Torsional Shear Stress, $\tau = 16T/\pi d^3$, where d represents diameter of the shaft

Maximum Shear Stress theory, $\tau_{max} = \sqrt{\left(\frac{\sigma_x - \sigma_y}{2}\right)^2 + \tau_{xy}^2}$

Factor of Safety (FS) = Ultimate Stress/Allowable Stress

Since $\sigma_x = \sigma_y = 0$, $\tau_{max} = 25.46 \text{ X } 10^3/d^3$

Therefore $25.46 \text{ X } 10^3/d^3 = \sigma_y/(2*FS) = 350*10^6/(2*2.5)$

Hence, d = 71.3 mm

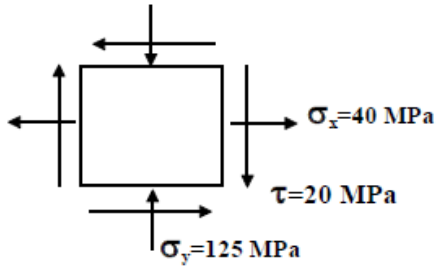

Numerical-2: The state of stress at a point for a material is shown in the following figure Find the factor of safety using (a) Maximum shear stress theory Take the tensile yield strength of the material as 400 MPa.

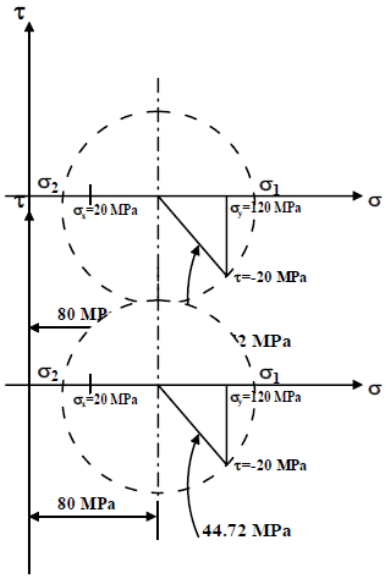

From the Mohr's circle shown below we determine,

σ_1 = 42.38MPa and
σ_2 = -127.38MPa

from Maximum Shear Stress theory

$(\sigma_1 - \sigma_2)/2 = \sigma_y/(2*FS)$

By substitution and calculation factor of safety FS = 2.356

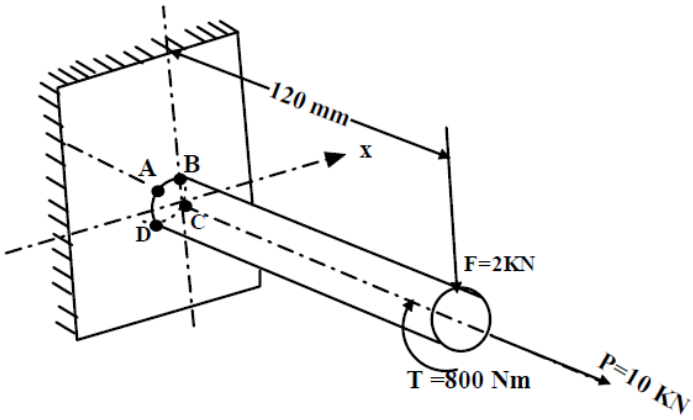

Numerical-3: A cantilever rod is loaded as shown in the following figure. If the tensile yield strength of the material is 300 MPa determine the

rod diameter using (a) Maximum principal stress theory (b) Maximum shear stress theory

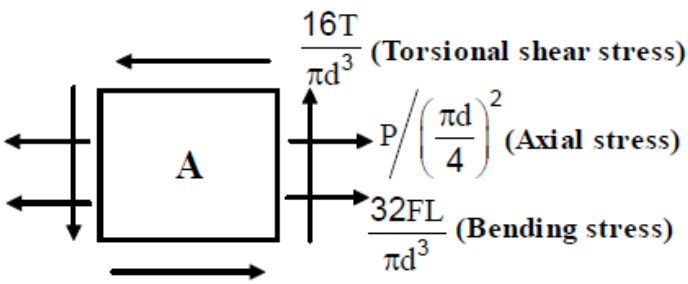

At the outset it is necessary to identify the mostly stressed element. Torsional shear stress as well as axial normal stress is the same throughout the length of the rod but the bearing stress is largest at the welded end. Now among the four corner elements on the rod, the element A is mostly loaded as shown in following **figure**

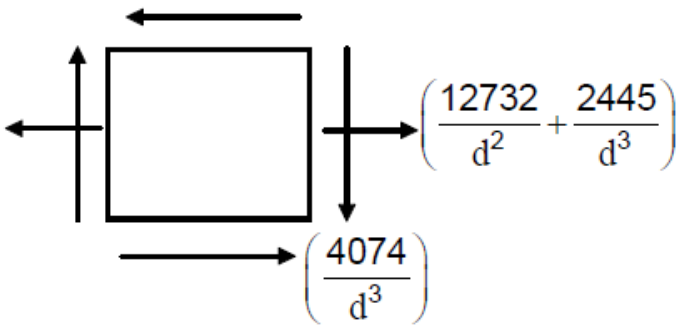

Shear stress due to bending VQ/It is also developed but this is neglected due to its small value compared to the other stresses. Substituting values of T, P, F and L, the elemental stresses may be shown as in following **figure.**

The principal stress for the case is determined by the following equation,

$$\sigma_{1,2} = \frac{1}{2}\left(\frac{12732}{d^2} + \frac{2445}{d^3}\right) \pm \sqrt{\frac{1}{4}\left(\frac{12732}{d^2} + \frac{2445}{d^3}\right)^2 + \left(\frac{4074}{d^3}\right)^2}$$

By Maximum Principal Stress Theory, Setting, $\sigma_1 = \sigma_y$ we get d = 26.67mm

By maximum shear stress theory by setting $(\sigma_1 - \sigma_2)/2 = \sigma_y/2$, we get, d = 30.63mm

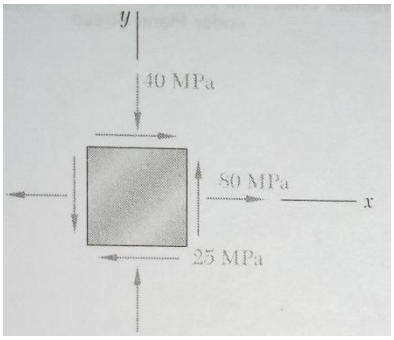

Numerical-4: The state of plane stress shown occurs at a critical point of a steel machine component. As a result of several tensile tests it has been found that the tensile yield strength is σ_y=250MPa for the grade of steel used. Determine the factor of safety with respect to yield using maximum shearing stress criterion.

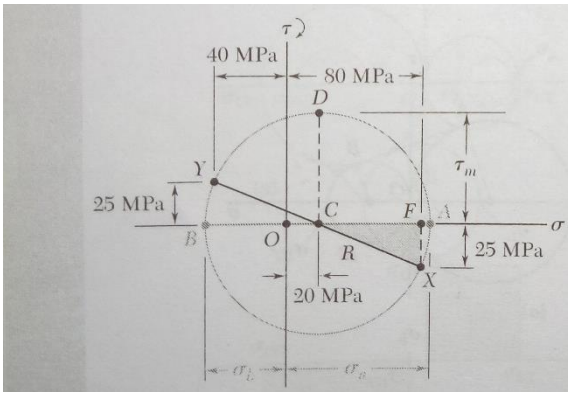

Construction of the Mohr's circle determines

σ_{avg} = ½ (80-40) = 20MPa and $\tau_m = (60^2+25^2)^{1/2}$ = 65MPa
σ_a= 20+65 = 85 MPa and σ_b= 20-65 = -45 MPa

The corresponding shearing stress at yield is τ_y= ½ σ_y = ½ (250) = 125MPa

Factor of safety, FS = τ_m / τ_y = 125/65 = 1.92

Summary:
Different types of loading and criterion for design of structural members/machine parts subjected to static loading based on different failure theories have been discussed. Development of yield surface and optimization of design criterion for ductile and brittle materials were illustrated.

<u>Assignments:</u>

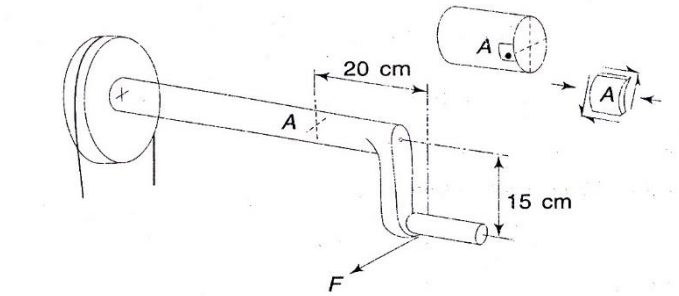

Assignment-1: A Force F = 45,000N is necessary to rotate the shaft shown in the following figure at uniform speed. The crank shaft is made of ductile steel whose elastic limit is 207,000 kPa, both in tension and compression. With E = 207 X 10^6 kPa and ν = 0.25, determine the diameter of the shaft using maximum shear stress theory, using factor of safety = 2. Consider a point on the periphery at section A for analysis **(Answer, d = 10.4 cm)**

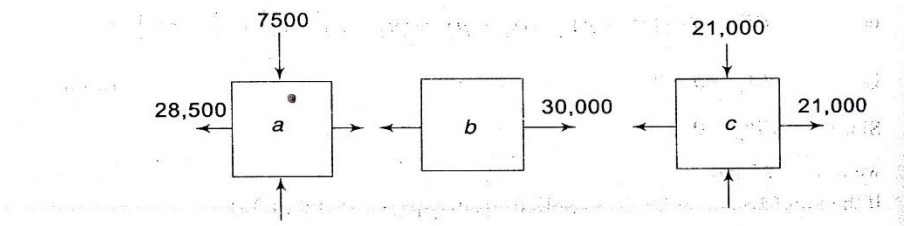

Assignment-2: Following figure shows three elements a, b and c subjected to different states of stress. Which one of these three, do you think will yield first according to i) maximum stress theory, ii) maximum strain theory, and iii) maximum shear stress theory? Assume Poisson's ratio ν = 0.25 **[Answer: i) b, ii) a, and iii) c]**

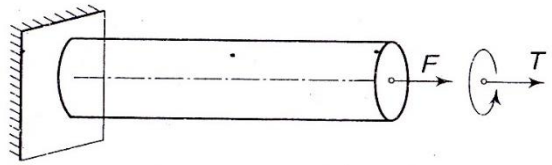

Assignment-3: Determine the diameter of a ductile steel bar if the tensile load F is 35,000N and the torsional moment T is 1800N.m. Use factor of safety = 1.5. E = $207*10^6$kPa and σ_{yp} = 207,000kPa. Use the maximum shear stress theory. **(Answer: d = 4.1cm)**

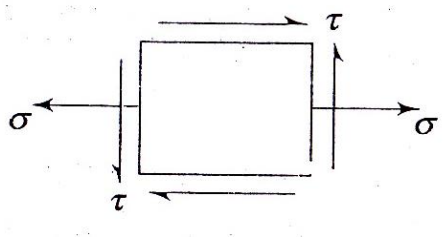

Assignment-4: At a pint in a steel member, the state of stress shown in Figure. The tensile elastic limit is 413.7kPa. If the shearing stress at a point is 206.85kPa, when yielding starts, what is the tensile stress σ at the point according to maximum shearing stress theory? **(Answer: Zero)**

Reference:

1. Ferdinand P. Beer, E Russel Johnston Jr., John T. Dewolf and David F. Mazurek, ***Mechanics of Materials*** (SI Units), 5th Edition, Tata McGraw Hill Private Limited, New Delhi
2. L. S. Srinath, ***Advanced Mechanics of Solids***, McGraw Hill, 2009
3. ***NPTEL Lecture Notes***, Version 2 ME, IIT Kharagpur, (http://nptel.ac.in/courses/Webcourse-contents/IIT%20Kharagpur/Machine%20design1/pdf/Module-3_lesson-1.pdf)